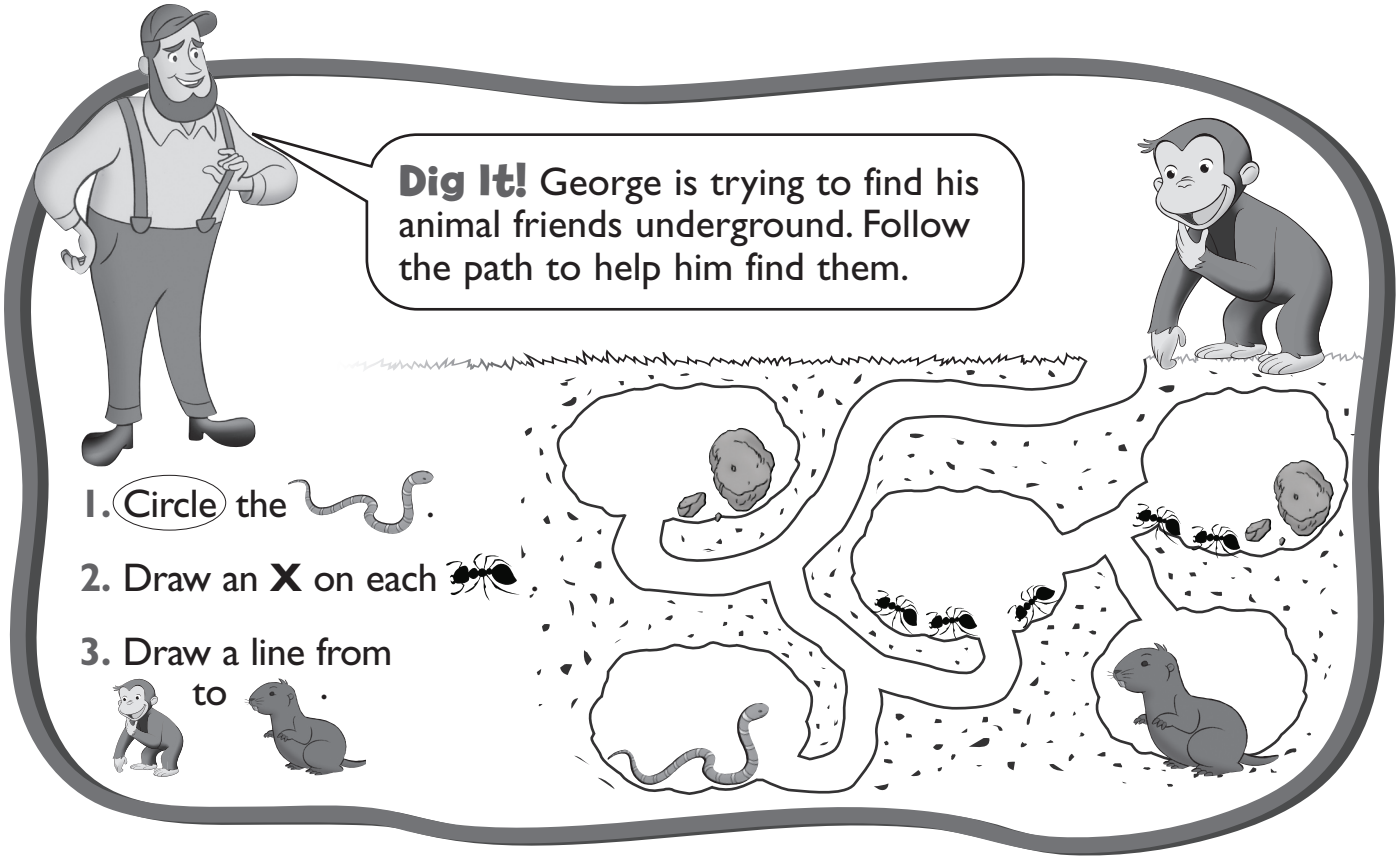

Dig It! George is trying to find his animal friends underground. Follow the path to help him find them.

1. Circle the .
2. Draw an **X** on each .
3.

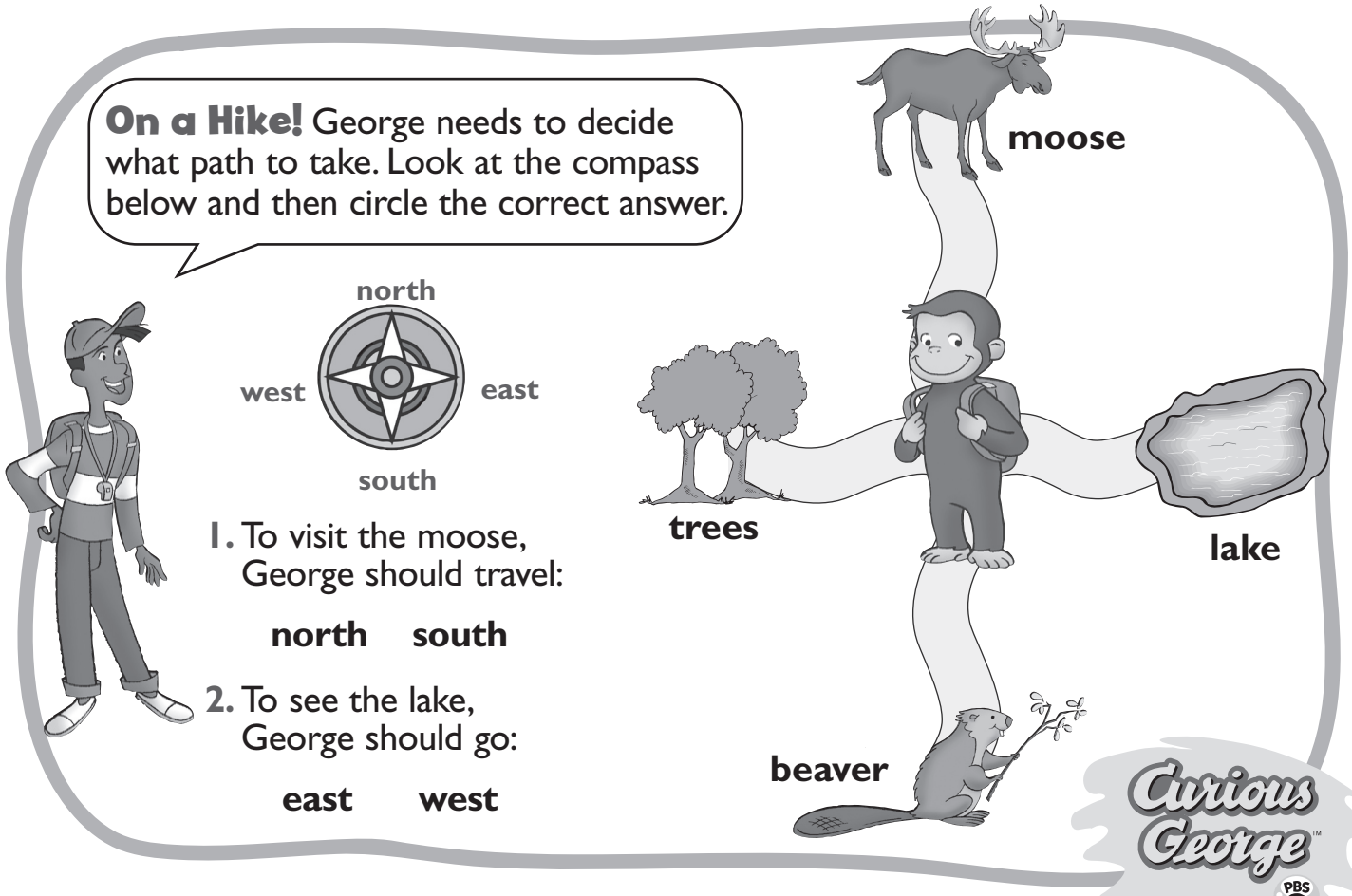

Draw a line from to .

On a Hike! George needs to decide what path to take. Look at the compass below and then circle the correct answer.

north
west east
south

1. To visit the moose, George should travel:

   north **south**

2. To see the lake, George should go:

   east **west**

Curious George™ PBS KIDS

pbskids.org/curiousgeorge

Produced by IMAGINE™ WGBH UNIVERSAL UNIVERSAL STUDIOS FAMILY PRODUCTIONS

Funded by SheaHomes Caring since 1881 amazon.com grocery CHUCK E. CHEESE'S SUN-MAID

CG:TM & © 2007 Universal Studios and/or HMCo. PBS KIDS (R) Public Broadcasting Service. FOR PROMOTIONAL PURPOSES ONLY.